Features of a clock

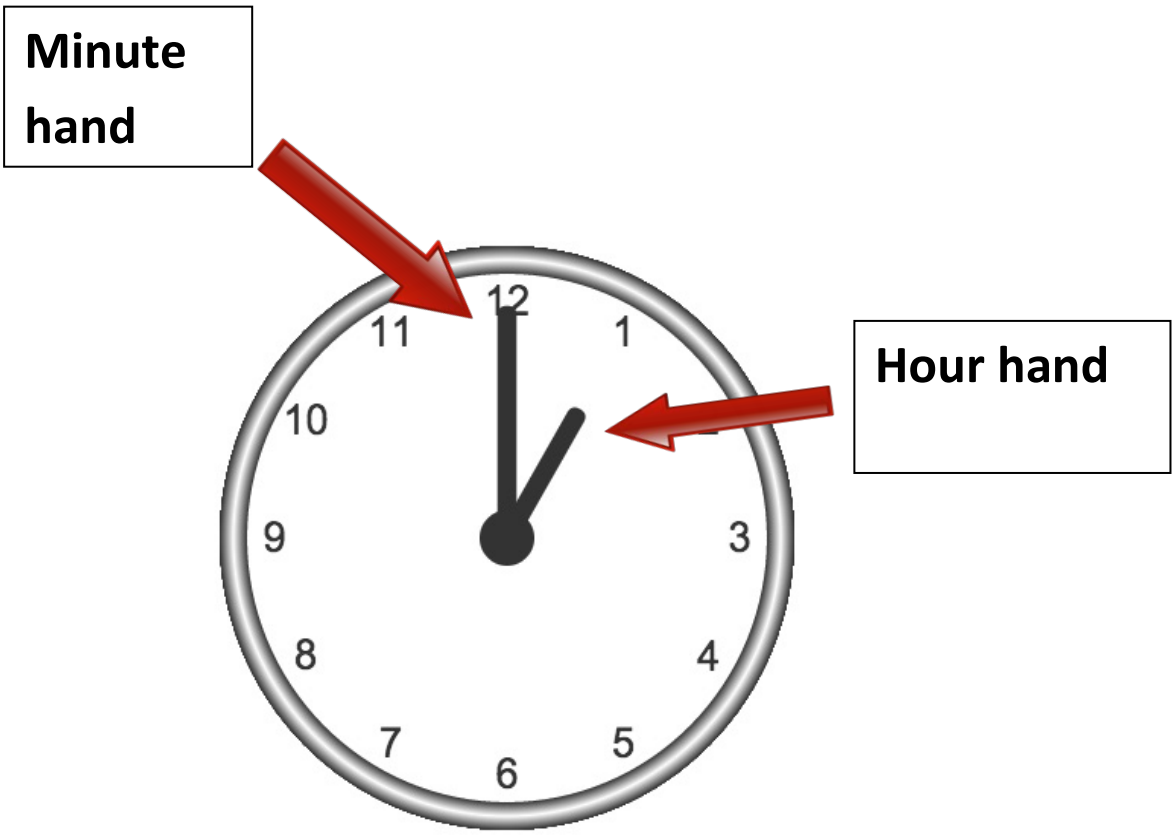

The big hand is the minute hand and the small hand is the hour hand.

O-clock

When the minute hand is pointing to 12 it is O'clock.

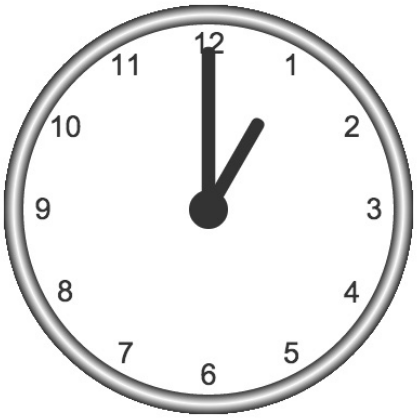

The time on this clock is 1 O'clock because the hour hand is pointing to 1 and the minute hand is pointing to O'clock.

Write the time on the clocks below

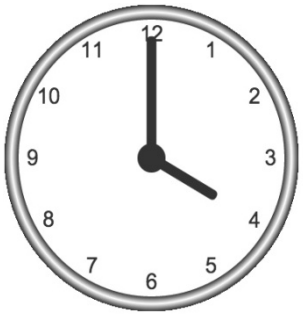

_____ O'clock

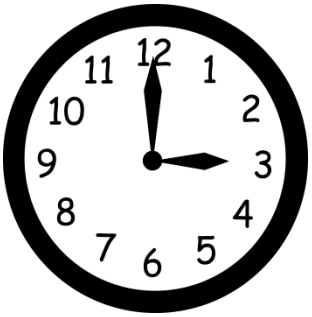

_____ O'clock

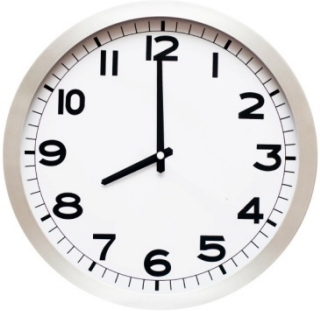

_____ O'clock

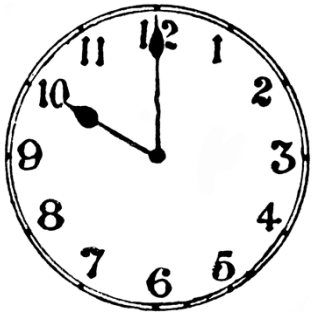

_____ O'clock

Half past

When the minute hand is pointing to the 6 it means it is half past.

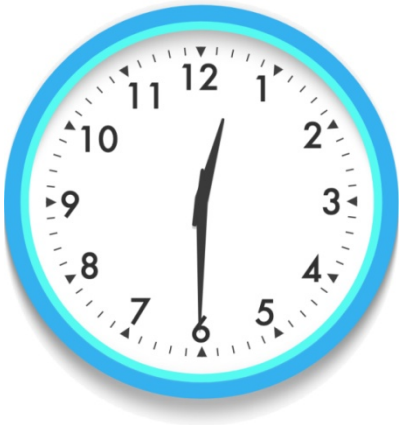

The time on this clock is half past 12 because the hour hand is pointing to just after 12 and the minute hand is pointing to 6.

Write the correct time underneath each clock. The first one has been done for you.

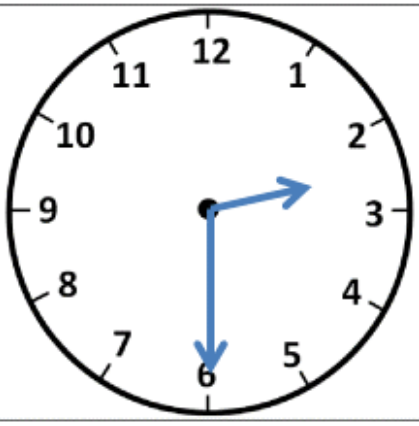	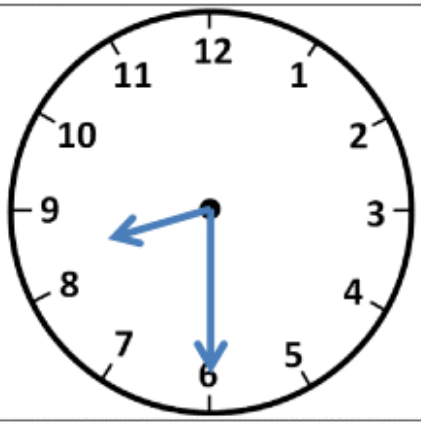	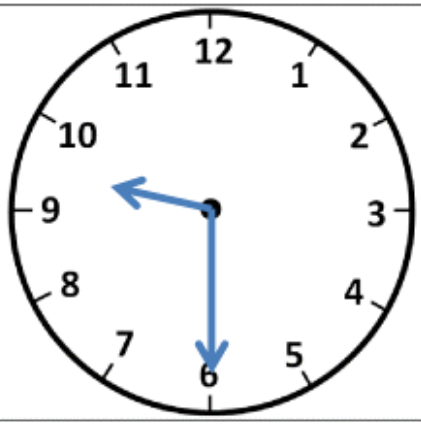
Half past 2		
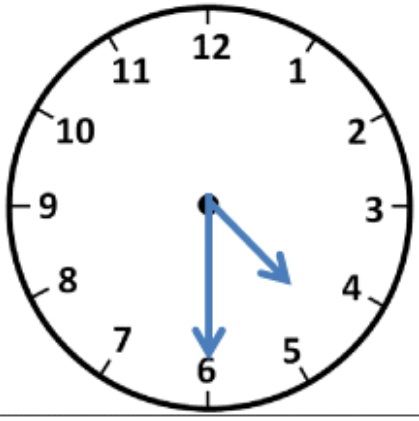	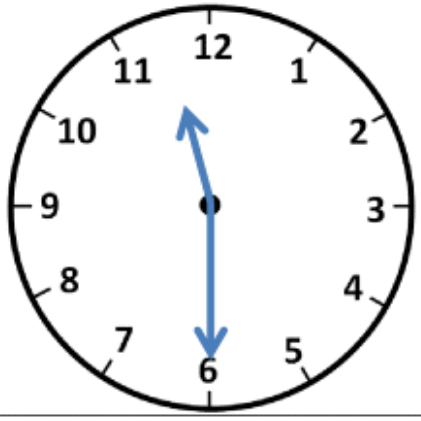	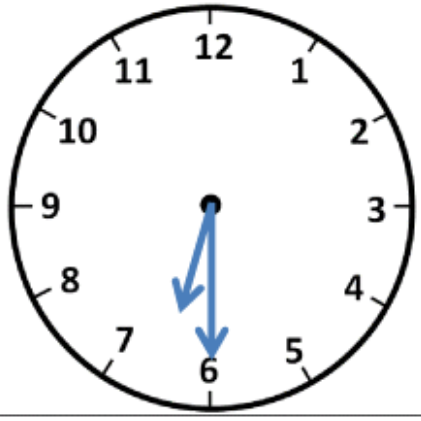