POST OF ASSISTANT TRAINING OFFICER (STENOGRAPHY-ENGLISH) IN TAMIL NADU EMPLOYMENT TRAINING SUBORDINATE SERVICE AND JUNIOR TECHNICAL ASSISTANT IN TEXTILE DEPARTMENT IN TAMIL NADU GENERAL SUBORDINATE SERVICE.

COMPUTER BASED TEST

PAPER - I - STENOGRAPHY IN ENGLISH (DIPLOMA STANDARD)

1. Correct method of practicing shorthand outline is

(A) Practice at regular intervals

(B) Practice of an hour a day

(C) Practice three hours per week

(D) Practice two hours every alternate days

(E) Answer not known

2. The outline 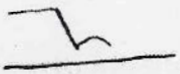 refers to

(A) Company meet

(B) Cabinet meeting

(C) Committee meeting

(D) Government meeting

(E) Answer not known

3. Which of the following statements are true?

(a) Practice note taking every week

(b) Vary your dictation matter as much as possible

(c) Always write in position

(d) Reading atleast a portion of every note taken is not needed

(A) (a), (b) and (c) are correct

(B) (b), (c) and (d) are correct

(C) (b) and (c) are correct

(D) (a), (c) and (d) are correct

(E) Answer not known

4. During note-taking, when a wrong outline has been written

(A) Increase the practice time

(B) Decrease the speed of writing

(C) Ignore the fact and go on

(D) Correct it immediately

(E) Answer not known

5. Choose the correct sentence regarding the method of note taking :

(A) Notes are taken on both sides of the book

(B) Notes are not written till the end of the page

(C) Notes are written on one side of the book

(D) Notes are written in longhand

(E) Answer not known

6. The curve 'M' is halved and thickened for the addition of

(A) 'T' only

(B) 'D' only

(C) P or B only

(D) P only

(E) Answer not known

7. Choose the correct outline for 'your worship' :

(A) 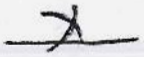

(B) 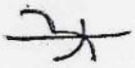

(C) 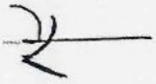

(D) 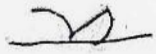

(E) Answer not known

8. Choose the correct outline 'executor' :

(A) 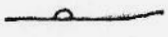

(B) 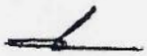

(C) 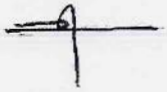

(D) 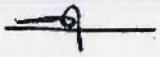

(E) Answer not known

9. The phrase "circumstantial evidence" is written correctly as

(A) 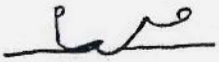

(B) 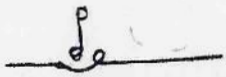

(C) 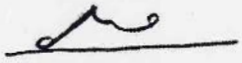

(D) 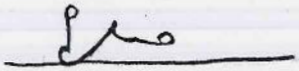

(E) Answer not known

10. Nationalisation of Railways comes under the phrases of

(A) Political phrases
(B) Business phrases
(C) Technical and Railway phrases
(D) Legal phrases
(E) Answer not known

11. The phrase "Houses of Parliament" is written as

(A) 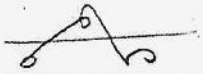
(B) 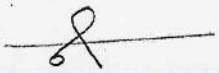
(C) 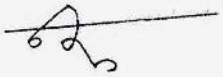
(D) 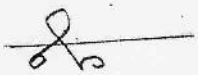
(E) Answer not known

12. "Leader of The House" is written as

(A) 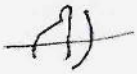
(B) 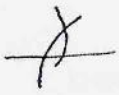
(C) 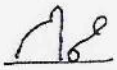
(D) 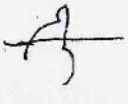
(E) Answer not known

13. Consonant "M" is intersected for the word

(A) Mark Major
(B) Money, Market
(C) Month, Mouth
(D) Many
(E) Answer not known

14. In intersections, the words "Political Party" is written as

(A) 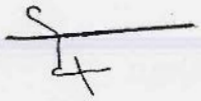

(B) 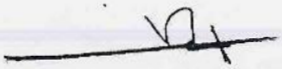

(C) 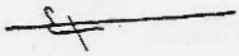

(D) 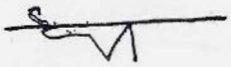

(E) Answer not known

15. In Intersection 'TH' is employed to represent

(A) Mark
(B) Thank
(C) Authority
(D) Therefore
(E) Answer not known

16. In which of the following words, "M" is employed in Intersections?

(A) Entry form
(B) Low-water mark
(C) Form of bequest
(D) British Government
(E) Answer not known

17. In Advanced Phraseography, the Loop 'NST' is used for the word

(A) Honest
(B) Next
(C) Minced
(D) Danced
(E) Answer not known

18. The phrase "My Dear Sir" is written as

(A) 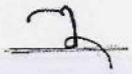

(B) 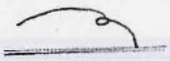

(C) 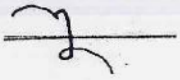

(D) 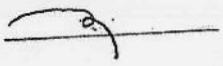

(E) Answer not known

19. In advanced phraseography, which of the following outline is not correct?

(A) Rather than

(B) No longer than

(C) Going on

(D) Smaller than

(E) Answer not known

20. Choose the correct outline for the words :

"I will consider"

"In this manner"

(A)

(B)

(C)

(D)

(E) Answer not known

21. How is the phrase 'by all means' written?

(A)

(B)

(C)

(D)

(E) Answer not known

22. In which percentage, the frequent occurrence, grammalogues and contractions of pitman shorthand are occupied in a sentence?

(A) 50 to 60
(B) 60 to 70
(C) 70 to 80
(D) 80 to 90
(E) Answer not known

23. The word "Amalgamation" is written as

(A) 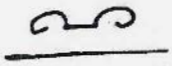
(B) 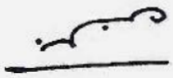
(C) 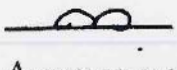
(D) 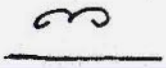
(E) Answer not known

24. The word "Subscription" is written as

(A) 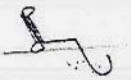
(B) 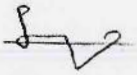
(C) 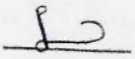
(D) 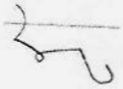
(E) Answer not known

25. The word "Production" is written as

(A) 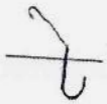
(B) 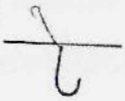
(C) 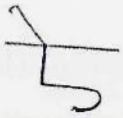
(D) 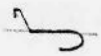
(E) Answer not known

26. Contracted outlines are generally written

(A) On the line
(B) Above the line
(C) Through the line
(D) (A), (B) and (C)
(E) Answer not known

27. Choose the correct outline for 'Imperfection' :

(A) 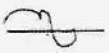
(B) 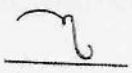
(C) 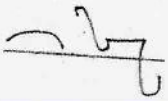
(D) 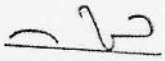
(E) Answer not known

28. In contractions, which of the following word is formed by medial omission?

(A) Perform
(B) Thankful
(C) Satisfactory
(D) Irregular
(E) Answer not known

29. Which of the following statements relating to contractions is/are correct?

(i) 'K' or 'G' is omitted between 'ng' and 't' or between 'ng' and 'sh' when no vowel occurs immediately after 'k' or 'g';

(ii) Medial 't', immediately following circle 's' may be omitted in many words;

(iii) A prefix or suffix may not be attached to a contracted outline;

(iv) Derivatives are formed from contracted outlines by attaching a prefix or a suffix.

(A) (i), (ii) and (iii) are correct
(B) (i), (ii) and (iv) are correct
(C) (i), (iii) and (iv) are correct
(D) (ii), (iii) and (iv) are correct
(E) Answer not known

30. The phrase "at the same time" is expressed by:

(A) 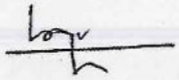

(B) 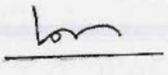

(C) 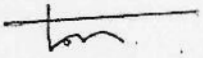

(D) 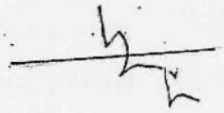

(E) Answer not known

31. In the word 'Preferment', 'ment' is expressed by using

(A) M halved N hook

(B) Stroke M, N and T

(C) N halved

(D) Stroke N and T

(E) Answer not known

32. Choose the correct outline for 'tying'

(A) 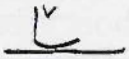

(B) 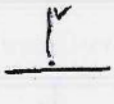

(C) 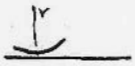

(D) 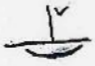

(E) Answer not known

33. The suffix-ment in contracted form is represented by

(A) 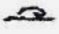

(B) 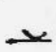

(C) 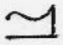

(D) 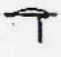

(E) Answer not known

34. Self-Com or Self con is indicated by

(A) A circle in the first place before a stroke

(B) A disjoined circle 'S' written in the position of the con dot

(C) A circle in the second place after a stroke

(D) A circle in the first place after a stroke

(E) Answer not known

35. The word 'Self-defence' is written as

(A) 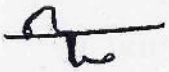

(B) 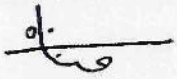

(C) 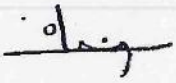

(D) 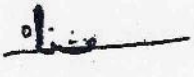

(E) Answer not known

36. Match correctly the prefixes with their corresponding short forms :

(a)	Accom	1.	By omitting the N
(b)	Intro	2.	Disjoined M
(c)	Magna	3.	Double length ntr
(d)	Trans	4.	Stroke K

	(a)	(b)	(c)	(d)
(A)	4	3	1	2
(B)	4	2	3	1
(C)	2	4	1	3
(D)	4	3	2	1

(E) Answer not known

37. Choose the correct outlines for the following :

1. Transgression
2. Self-control

(A) 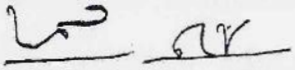

(B) 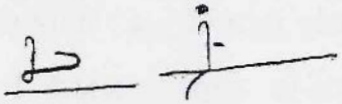

(C) 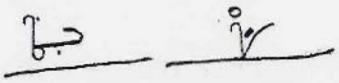

(D) 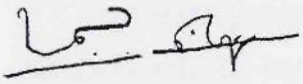

(E) Answer not known

38. Match the following and select your answer using the codes given below :

	List I		List II
(a)	Initial com	1.	Expressed by 'ntr'
(b)	Medial com	2.	Formed by contracted by omitting 'n'
(c)	Trans	3.	Represented by a light dot at the beginning of the following stroke
(d)	Intro	4.	By disjoining the form immediately following

	(a)	(b)	(c)	(d)
(A)	2	3	1	4
(B)	1	3	2	4
(C)	3	4	2	1
(D)	4	1	3	2

(E) Answer not known

39. Pick out the correct sentences from the following by using the codes given below :

(1) The small hook for 'in' is never used in negative words.

(2) Only joined K is used to represent accom or accommo.

(3) Self-is represented by a disjoined circle written close to the following stroke.

(A) (1) and (2) are correct

(B) (2) and (3) are correct

(C) (1) and (3) are correct

(D) (1), (2) and (3) are correct

(E) Answer not known

40. A light dot written at the beginning of a stroke represents the sound of

(A) Com, Con

(B) Self

(C) Accom

(D) 'Ing'

(E) Answer not known

41. Choose the correct outline for 'Conversation'

(A) 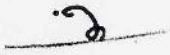

(B) 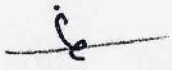

(C) 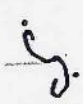

(D) 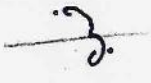

(E) Answer not known

42. The outline for the word, 'Words-worth' is written as

(A) 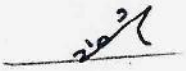

(B) 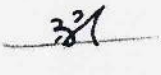

(C) 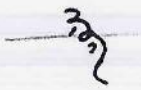

(D) 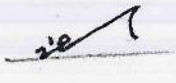

(E) Answer not known

43. A left semicircle is written in the middle of a word to represent the sounds

(A) Wah, wō, wē or their corresponding short sounds

(B) Wah, wā, wē or their corresponding short sounds

(C) Waw, wō, wōo or their corresponding short sounds

(D) Waw, wā, wōo or their corresponding short sounds

(E) Answer not known

44. Choose the correct outlines for the following words :

(1) Break water

(2) Weakness

(A) (1) 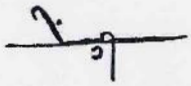 (2) 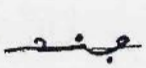

(B) (1) 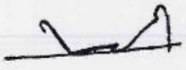 (2) 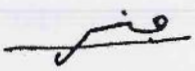

(C) (1) 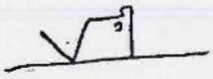 (2) 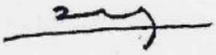

(D) (1) 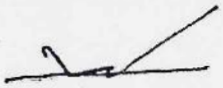 (2) 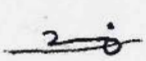

(E) Answer not known

45. How will you write the word 'Hunger'?

(A) 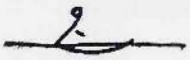

(B) 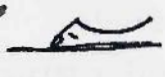

(C) 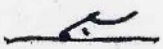

(D) 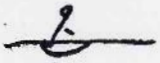

(E) Answer not known

46. Consider the following statements :

(i) All double length downstrokes are written through the line.

(ii) All double length horizontals are written on the line.

(iii) All double length upstrokes are written above or on, or through the line according to the first vowel heard.

(iv) All double length horizontals are written either above the line or on the line according to the first vowel heard.

Which of the above statement is/are correct?

(A) (i), (ii) and (iii)
(B) (ii), (iii) and (iv)
(C) (i), (iii) and (iv)
(D) (i), (ii) and (iv)
(E) Answer not known

47. The word 'wonderful' is represented in grammalogue as

(A) 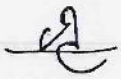
(B) 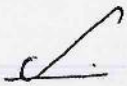
(C) 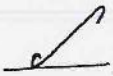
(D) 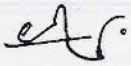
(E) Answer not known

48. When the present tense of a verb of more than one syllable is written with either double length character or a hooked form, the past tense is written with

(A) Doubling principle
(B) Halving principle
(C) Full length of the stroke
(D) (A) and (B)
(E) Answer not known

49. The correct outline for "centralisation" is

(A) 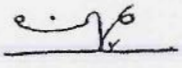

(B) 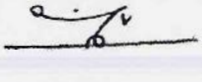

(C) 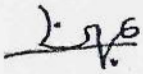

(D) 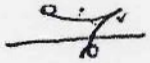

(E) Answer not known

50. Which of the following statements are correct?

Doubling principle must not be applied to straight strokes unless

(1) It follows a circle or stroke consonant

(2) It has a final hook

(3) It has an attached final triphone

(4) It has an attached final diphthong

(A) 1, 2 and 3 are correct

(B) 1, 2 and 4 are correct

(C) 1, 3 and 4 are correct

(D) 2, 3 and 4 are correct

(E) Answer not known

51. Choose the correct outline for the word 'Artificial' :

(A) 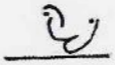

(B) 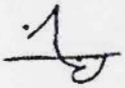

(C) 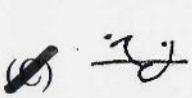

(D) 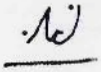

(E) Answer not known

52. The outline for 'Rents' is written as :

(A) 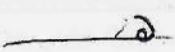

(B) 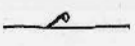

(C) 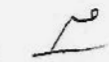

(D) 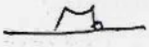

(E) Answer not known

53. Halving a stroke in length indicates the addition of

(A) t or th
(B) s or SH
(C) t or d
(D) f or v
(E) Answer not known

54. The word 'Fiat' should be written based on the rule of

(A) Halving a stroke in length indicate the addition of T or D
(B) When a triphone immediately precedes t or d halving principle is not employed
(C) In words of one syllable light stroke without a final hook or joined diphthong
(D) More distinctive outline is obtained by the use of the stroke t or d
(E) Answer not known

55. Choose the correct outlines for the following from the answers given below :

1. Sorrowed
2. Hampered
3. Twilight

(A) 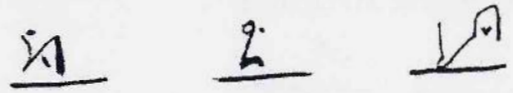

(B) 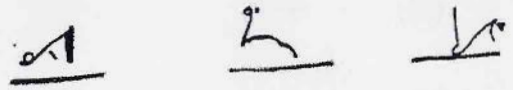

(C) 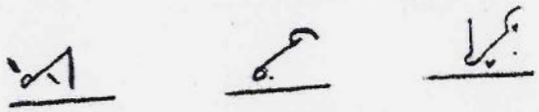

(D) 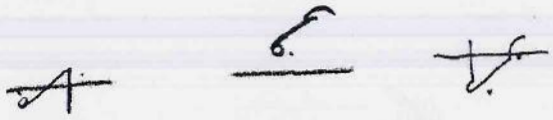

(E) Answer not known

56. Choose the correct outline for 'dwelt' :

(A) 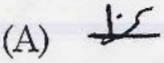
(B) 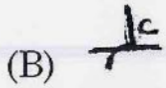
(C) 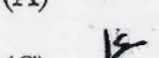
(D) 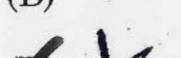
(E) Answer not known

57. The signs for rt and lt are written downward after

(A) m and ng
(B) n and ng
(C) ng and l
(D) n and r
(E) Answer not known

58. Halving for 'T' only is made when

(A) In words of one syllable light strokes without a final hook or a joined diphthong
(B) In words of more than one syllable heavy strokes with final hook or a diphthong
(C) In words of one syllable heavy strokes without a final hook or a joined diphthong
(D) In words of more than one syllable light strokes with a final hook or a joined diphthong
(E) Answer not known

59. A single syllable heavy strokes without a final hook or joined Diphthongs are halved for

(A) Ture only
(B) 'T' only
(C) 'D' only
(D) THR only
(E) Answer not known

60. A large initial hook to 'k', 'g' represents addition of

(A) L
(B) W
(C) R
(D) S
(E) Answer not known

61. Which of the following is represented by a large initial hook to l?

(A) W
(B) Wh
(C) R
(D) T
(E) Answer not known

62. Small initial hook to represents

(A) R
(B) L
(C) W
(D) Wh
(E) Answer not known

63. Choose the correct strokes for the following words :

1. Imply
2. Impel

(A) 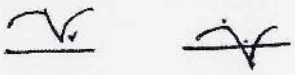
(B) 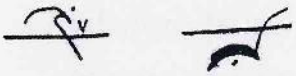
(C) 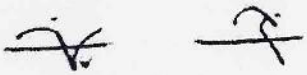
(D) 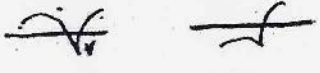
(E) Answer not known

64. Consider the following statements relating to 'Shun' hook :

(i) Written inside curves.

(ii) Written with left motion after fk/fg.

(iii) When added to straight strokes with initial attachment written opposite to initial attachment.

(iv) On the side opposite to last vowel when following a straight stroke without an initial attachment.

Which of the above statement is/are correct?

(A) (ii), (iii) and (iv)
(B) (i), (ii) and (iv)
(C) (i), (ii) and (iii)
(D) (i), (iii) and (iv)
(E) Answer not known

65. F/V hooks are written to straight strokes with

(A) Final Left Motion
(B) Initial Right Motion
(C) Initial Left Motion
(D) Final Right Motion
(E) Answer not known

66. Consider the statements :

(a) A small final hook struck by the Right motion adds 'n' to straight strokes.

(b) A large final hook adds 'n' to curves.

(c) There is no f or v hook to curves.

(d) A small final hook struck by the left motion adds 'f' or 'v' to straight strokes.

Which of the statements given above is/are correct?

(A) (a) and (b) are only correct
(B) (a) and (c) are only correct
(C) (a), (c), (d) are only correct
(D) (c) and (d) are only correct
(E) Answer not known

67. Match the following with their outlines :

(a) Mention 1. 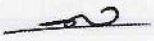

(b) Examination 2. 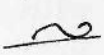

(c) Location 3. 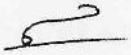

(d) Selection 4. 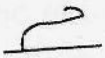

	(a)	(b)	(c)	(d)
(A)	2	1	3	4
(B)	2	1	4	3
(C)	1	3	2	4
(D)	3	2	4	1

(E) Answer not known

68. A large final hook represents :

(A) N (B) F or V

(C) Shun (D) T or D

(E) Answer not known

69. A small final hook struck by the right motion to straight strokes represents addition of

(A) N (B) Shun

(C) F (D) V

(E) Answer not known

70. After the stroke T, D, J shun hook is written

(A) Right motion (B) On the Right side

(C) Left Motion (D) Left side

(E) Answer not known

71. The hook 'n' and downward 'r' are used for the representation of the final syllable 'ner' when following a

(A) Straight downstroke
(B) Horizontal stroke
(C) Straight upstroke
(D) Curved stroke
(E) Answer not known

72. The consonant way and yay are not hooked Initially for the character

(A) CHAY
(B) 'RAY' RAY [R]
(C) 'P'
(D) ' T '
(E) Answer not known

73. The right curves FL, VL are used only after :-

(A) Straight down strokes and horizontals
(B) Straight upstrokes and horizontals
(C) Curved downstrokes and straight upstrokes
(D) Curved horizontals and downstrokes
(E) Answer not known

74. Choose the correct outline for the phrase 'As we can'

(A) 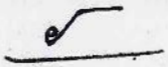
(B) 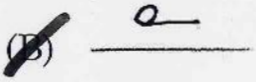
(C) 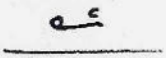
(D) 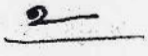
(E) Answer not known

75. How is the word 'himself' written in shorthand?

(A) 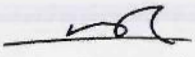
(B) 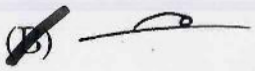
(C) 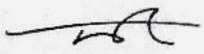
(D) 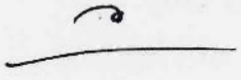
(E) Answer not known

76. Which of the following statements are correct?

Circle 'S' is written

1. Inside curves
2. With the right motion when joined to straight strokes not forming an angle
3. Outside angles formed by two straight strokes
4. With the left motion when joined to straight strokes not forming an angle

(A) 1, 2 and 3 are correct
(B) 1, 3 and 4 are correct
(C) 2, 3 and 4 are correct
(D) 1, 2 and 4 are correct
(E) Answer not known

77. The word "honesty" is represented by

(A) 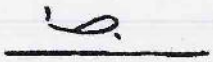
(B) 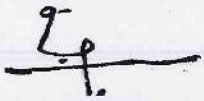
(C) 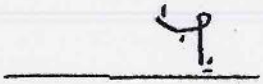
(D) 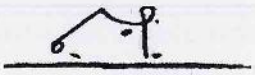
(E) Answer not known

78. A large initial circle written with the same motion as the circle S, represents

(A) SS
(B) SZ
(C) SW
(D) ST
(E) Answer not known

79. 'ST' Loop may be used

(A) Initially only
(B) Initially and Medially
(C) Medially only
(D) Initially, Medially or Finally
(E) Answer not known

80. A small loop represents

(A) Str
(B) Sw
(C) St
(D) Ss
(E) Answer not known

81. "str" loops cannot be written ;

(A) When no vowel occurs in between 'st' and 'r'
(B) When a lightly sounded vowel occurs between "st" and "r"
(C) When a strongly sounded vowel occurs between "st" and "r"
(D) Medially
(E) Answer not known

82. The word 'Tortuous' is written as

(A) 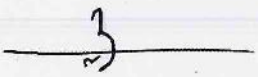
(B) 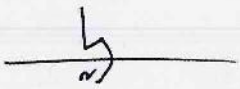
(C) 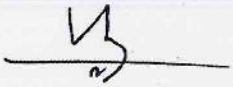
(D) 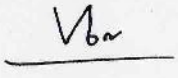
(E) Answer not known

83. The stroke 'S' 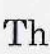 must be written

(A) when a vowel follows initial S
(B) when a vowel follows final S or Z
(C) when a vowel precedes initial S or when a vowel follows final S
(D) when a vowel precedes initial S
(E) Answer not known

84. Facility, linearity and legibility are the qualities of

(A) Grammalogues
(B) Contraction
(C) Special contraction
(D) Phraseogram
(E) Answer not known

85. The name given to the principle of joining word forms together and the resulting outline is called

(A) Phraseogram
(B) Logograms
(C) Dipthong
(D) Diphone
(E) Answer not known

86. Match the following :

(a) It will be 1. 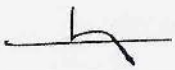

(b) It should be 2. 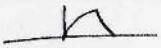

(c) It would be 3. 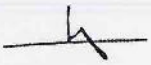

(d) It may be 4. 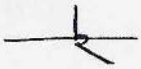

	(a)	(b)	(c)	(d)
(A)	2	3	1	4
(B)	3	2	4	1
(C)	1	3	2	4
(D)	2	3	4	1

(E) Answer not known

87. In which word Tick 'the' is not used?

(A) 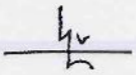

(B) 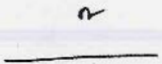

(C) 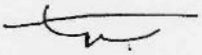

(D) 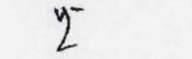

(E) Answer not known

88. When joined to k, m and upward l strokes the sign 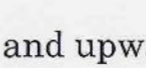 may be

(A) lengthened

(B) halved

(C) doubled

(D) shortened

(E) Answer not known

89. In shorthand full stop or period is represented by

(A) A small cross like 'x'

(B) A big dot like '.'

(C) A big cross like 'X'

(D) A small circle like '°'

(E) Answer not known

90. Match correctly the words with their corresponding outlines :

(a) Instruction 1. 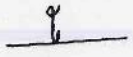

(b) Inscribe 2. 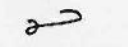

(c) Instructive 3. 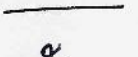

(d) Inscription 4. 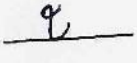

	(a)	(b)	(c)	(d)
(A)	2	3	4	1
(B)	3	4	1	2
(C)	4	1	2	3
(D)	3	4	2	1

(E) Answer not known

91. Match List - I correctly with List - II and select your answer using the codes given below :

List - I		List - II
(a) Impossible	1.	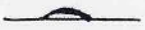
(b) Improvement	2.	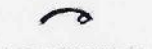
(c) Importance	3.	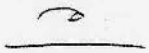
(d) Myself	4.	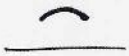

	(a)	(b)	(c)	(d)
(A)	3	4	1	2
(B)	4	3	2	1
(C)	2	1	4	3
(D)	4	1	2	3

(E) Answer not known

92. Which of the following statements regarding thin strokes are correct?

(i) They are written horizontally

(ii) They may be written downward and upward

(iii) Can be written upward only

(iv) Cannot be written downward

(A) Only (i), (iii) and (iv) correct

(B) (ii) and (iv) correct

(C) Only (i) and (ii) are correct

(D) (ii) and (iii) are correct

(E) Answer not known

93. Which of the following is correct?

Three lengths of a stroke followed in shorthand are

(A) Trible, double, half

(B) Full, trible, half

(C) Normal, half, trible

(D) Normal, half, double

(E) Answer not known

94. The consonants represented by upright or sloping curves are called

(A) Nasals

(B) Coalescents

(C) Continuants

(D) Explodents

(E) Answer not known

95. The first eight consonants, represented by straight strokes are called

(A) Explodents

(B) Continuants

(C) Nasals

(D) Liquids

(E) Answer not known

96. Consider the followings statements with reference to upward 'R' :

(i) In the middle generally upward 'R' is not used.

(ii) Before T, D, Ch, J and TH, upward 'R' is used.

(iii) After a single straight upstroke, it is used.

Which of the statements given above is/are correct?

(A) (i), (ii) and (iii)
(B) (ii) and (iii)
(C) (i) and (iii)
(D) (ii) only
(E) Answer not known

97. In which word dot 'H' is used?

(A) Hope
(B) Overhaul
(C) Inhuman
(D) Apprehensive
(E) Answer not known

98. 'H' is represented by a short tick when

(A) Following strokes 'm', 'n' downward 'r'
(B) Preceding strokes 'm', downward 'l', upward 'r'
(C) Preceding strokes 'm', 'l', downward 'r'
(D) Following strokes 'm', downward 'l', downward 'r'
(E) Answer not known

99. In which of the following words downward 'L' is not used?

(A) Overlook
(B) Unload
(C) Film
(D) Scale
(E) Answer not known

100. Which form of L is written finally after strokes n ⌣ and ng ⌣ ?

(A) Downward L
(B) Upward L
(C) Horizontally
(D) Both (A) and (B)
(E) Answer not known